Calculating Area

Name: _____ **Date:** _____

Calculate the area of each shape.

(1)

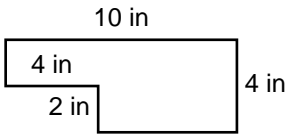

Area: 32 in^2

(2)

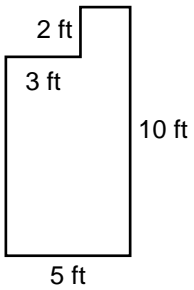

Area: _____

(3)

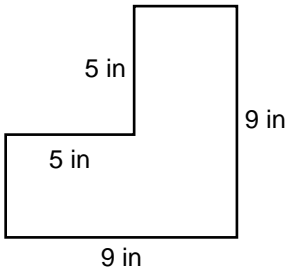

Area: _____

(4)

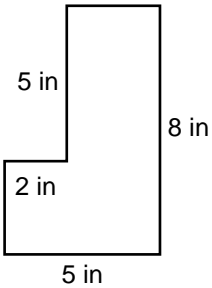

Area: _____

(5)

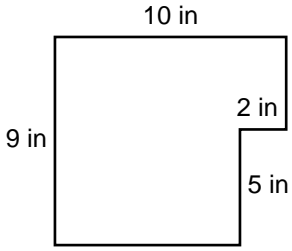

Area: _____

(6)

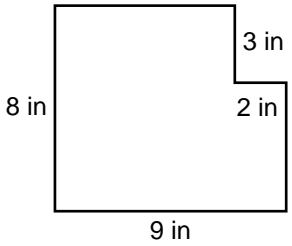

Area: _____

(7)

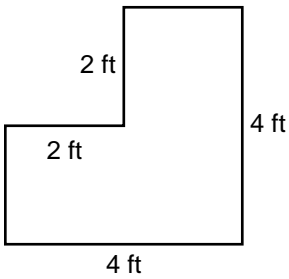

Area: _____

(8)

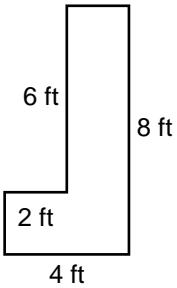

Area: _____

(9)

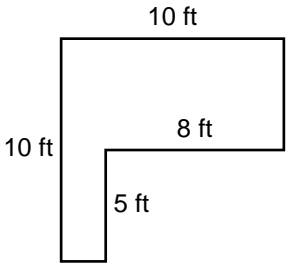

Area: _____

(10)

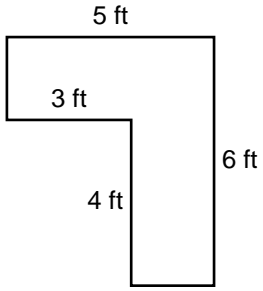

Area: _____

(11)

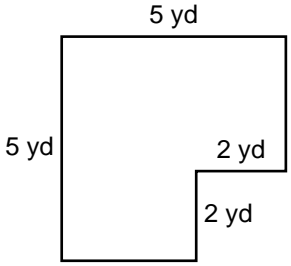

Area: _____

(12)

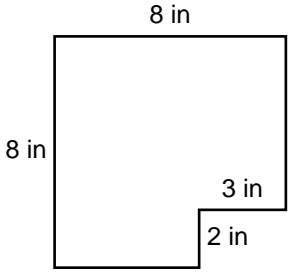

Area: _____

Copyright ©2015 WorksheetWorks.com