Name_____

Winter Constellations

Orion

_____

_____

_____

Canis Major

_____

_____

_____

Canis Minor

_____

_____

_____

Gemini

_____

_____

_____

Auriga

_____

_____

_____

Taurus

_____

_____

_____

Draw and label a picture of all of the circumpolar constellations in relation to each other. Be sure to label Polaris, the north star.