Name_____

Circumpolar Constellations

_____

_____

Ursa Major

_____

_____

_____

Ursa Minor

_____

_____

_____

Cepheus

_____

_____

_____

Casiopeia

_____

_____

_____

Draco

_____

_____

_____

Draw and label a picture of all of the circumpolar constellations in relation to each other. Be sure to label Polaris, the north star.